Naming angles

Name:	Class:	Date:

Mark	/ 10	%

1)

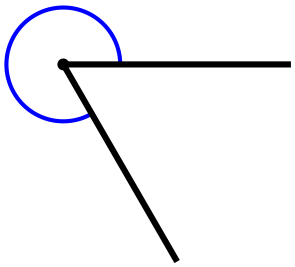

Name the type of angle shown below. [1]

2)

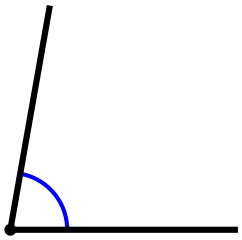

Name the type of angle shown below. [1]

Copyright Mathster.com 2014. Licensed by Your School with permission to redistribute

3)

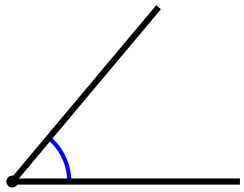

Name the type of angle shown below. [1]

4)

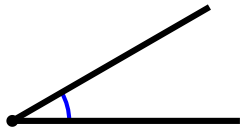

Name the type of angle shown below. [1]

Copyright Mathster.com 2014. Licensed by Your School with permission to redistribute

5)

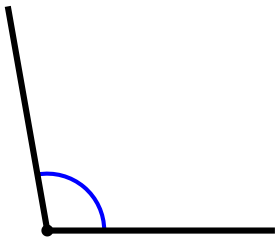

Name the type of angle shown below. [1]

6)

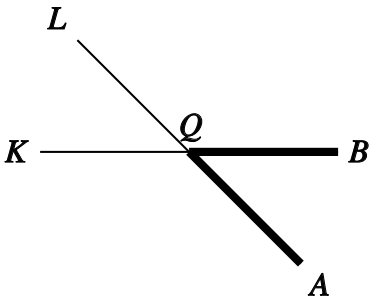

Name the highlighted angle by using the letters given. [1]

7)

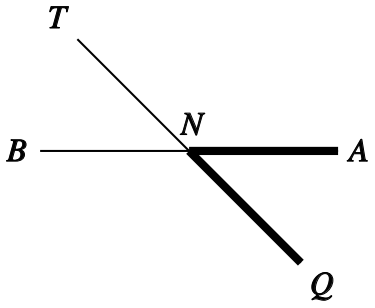

Name the highlighted angle by using the letters given. [1]

Copyright Mathster.com 2014. Licensed by Your School with permission to redistribute

8)

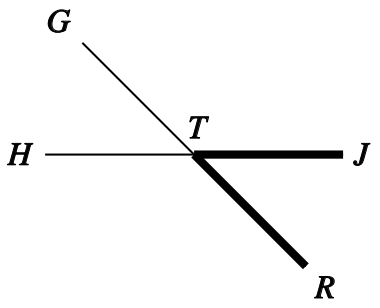

Name the highlighted angle by using the letters given. [1]

9)

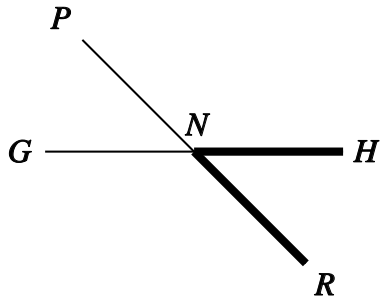

Name the highlighted angle by using the letters given. [1]

10)

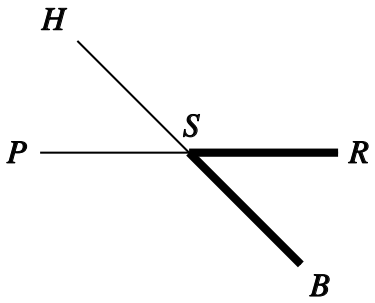

Name the highlighted angle by using the letters given. [1]

Copyright Mathster.com 2014. Licensed by Your School with permission to redistribute

Solutions for the assessment Naming angles

1) reflex

2) acute

3) acute

4) acute

5) obtuse

6) BQA or AQB

7) ANQ or QNA

8) JTR or RTJ

9) HNR or RNH

10) RSB or BSR

Copyright Mathster.com 2014. Licensed by Your School with permission to redistribute